24-hour clock

1 Here are some times.

06:15 13:07 09:29 19:53 21:40

01:36 15:19 04:42 08:00 20:00

a) Write the times into the correct part of the table.

am	pm

How did you know which time went where?
Talk to a partner.

b) Kim gets up at 8:00 am.

Which of the times from the table is this? _____

c) Scott goes to bed at 8:00 pm.

Which of the times from the table is this? _____

2 Match the times.

6:15 am	02:15
6:15 pm	16:15
4:15 pm	18:15
2:15 pm	14:15
2:15 am	06:15

3 Alex is planning her day.

a)

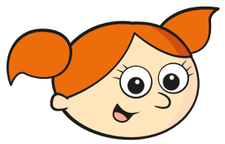

I will go to school at 8 o'clock in the morning.

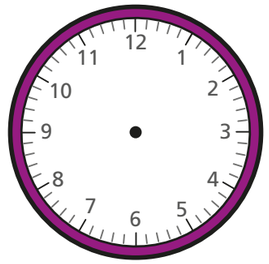

Show this time on each clock.
Use 24-hour time on the digital clock.

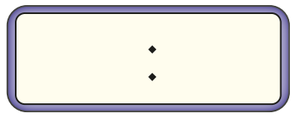

b)

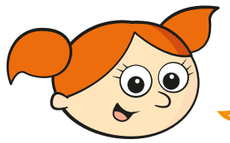

I will go to bed at 8:00 pm.

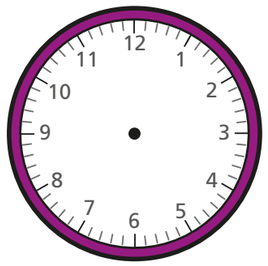

Show this time on each clock.
Use 24-hour time on the digital clock.

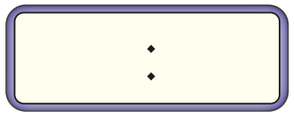

What is the same about your answers to parts a) and b)?
What is different?

© White Rose Maths 2020

4 Complete the sentences.

a) 07:45 is quarter to 8 in the _____.

b) 13:40 is twenty to 2 in the _____.

c) _____ is twenty-five past 8 in the morning.

d) _____ is quarter past 7 in the evening.

e) 15:45 is quarter to [ ] in the _____.

5

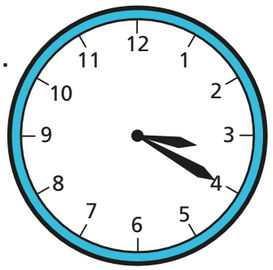

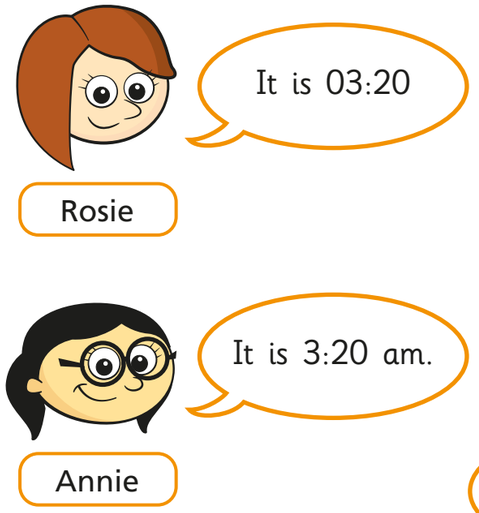

Rosie, Ron, Annie and Mo are telling the time.

Who is correct? Circle your answer.

Rosie **Ron** **Annie** **Mo** **can't tell**

Talk about it with a partner.

6 Write the times as 24-hour clock times.

a) 3:27 am _____ **b)** 3:27 pm _____

2:27 am _____ 4:27 pm _____

1:27 am _____ 5:27 pm _____

12:27 am _____ 6:27 pm _____

7 Write the 24-hour clock times using am and pm.

a) 04:14 _____ **e)** 13:27 _____

b) 09:41 _____ **f)** 19:17 _____

c) 12:56 _____ **g)** 20:48 _____

d) 00:56 _____ **h)** 23:09 _____

8

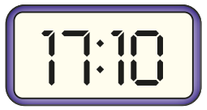

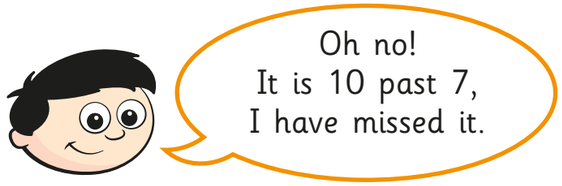

Dexter wants to watch a programme at 6:00 pm.

He looks at his clock and it shows this time.

Is Dexter correct? _____

Talk about it with a partner.

© White Rose Maths 2020